Rooster

P ② - Ⅰ - 1
〈Magnetic Plates〉

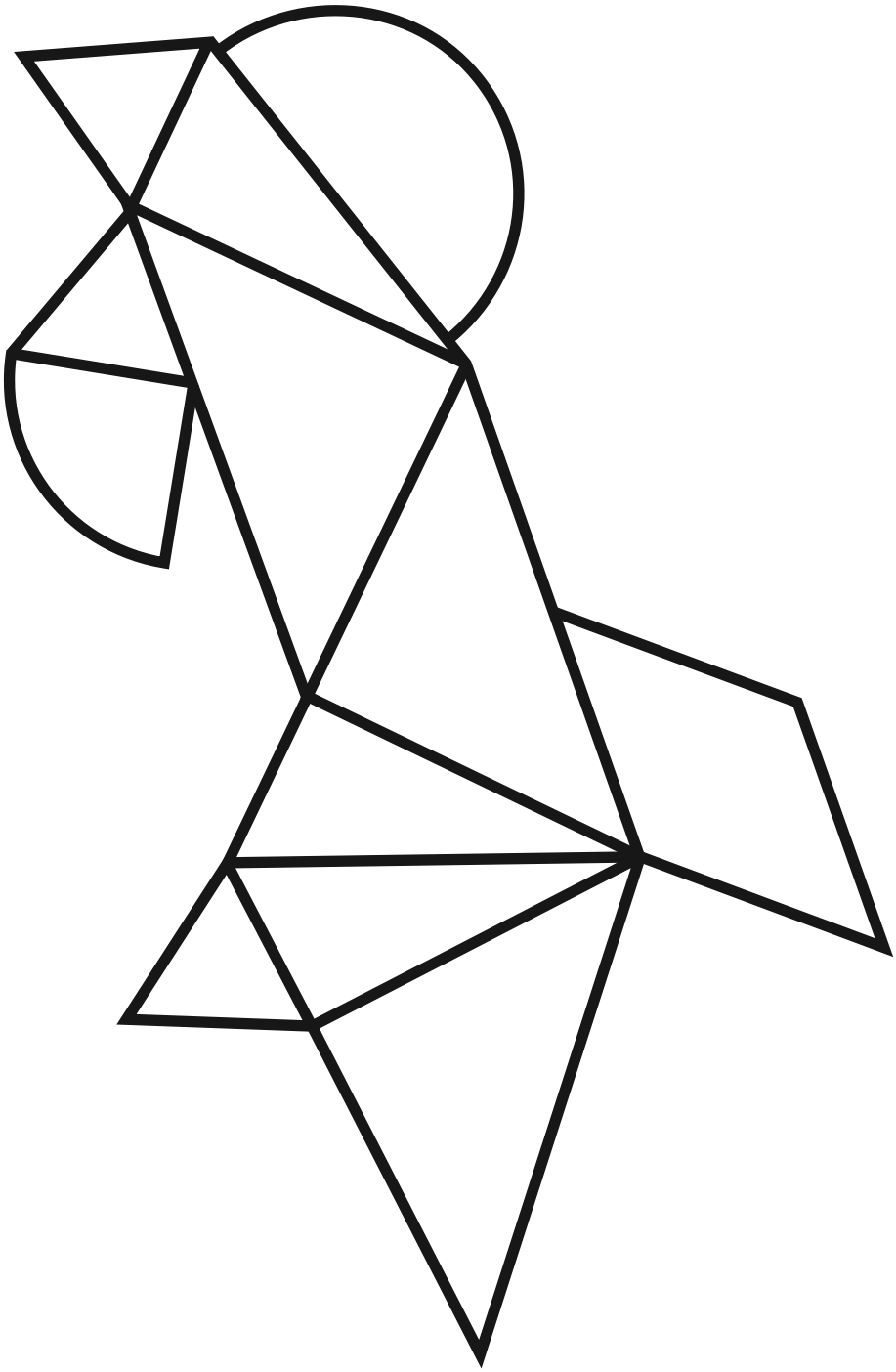

Height

Which one is taller? Circle the taller one.

(1)

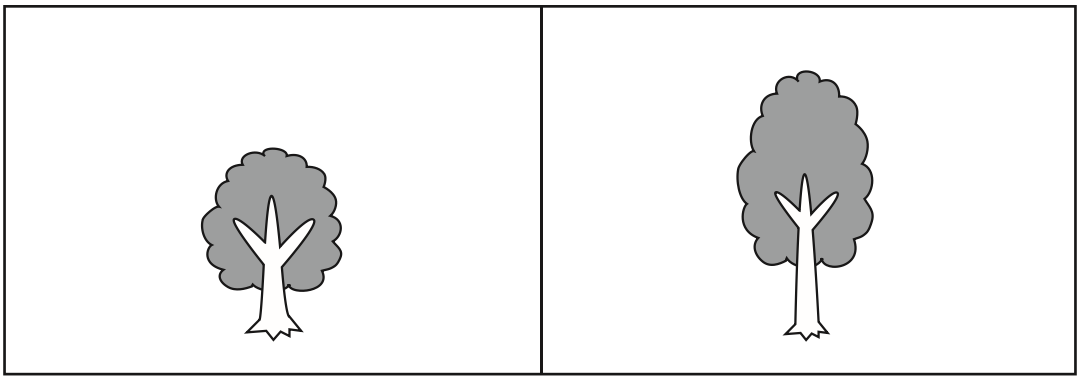

(2)

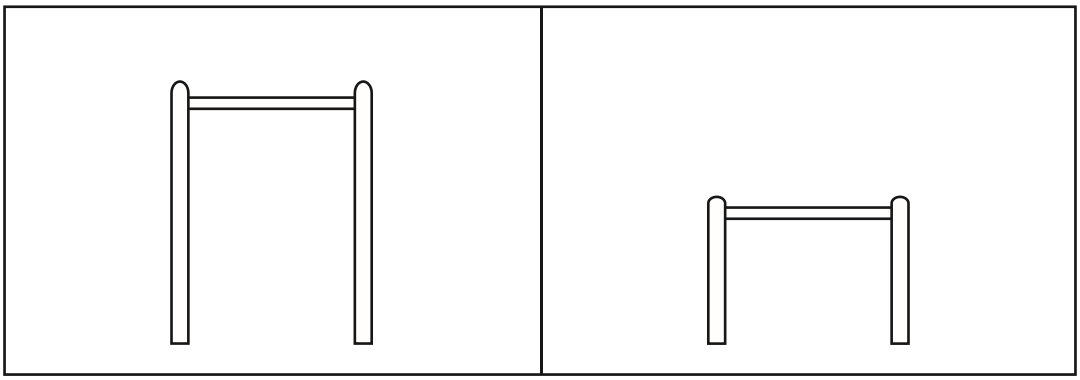

(3)

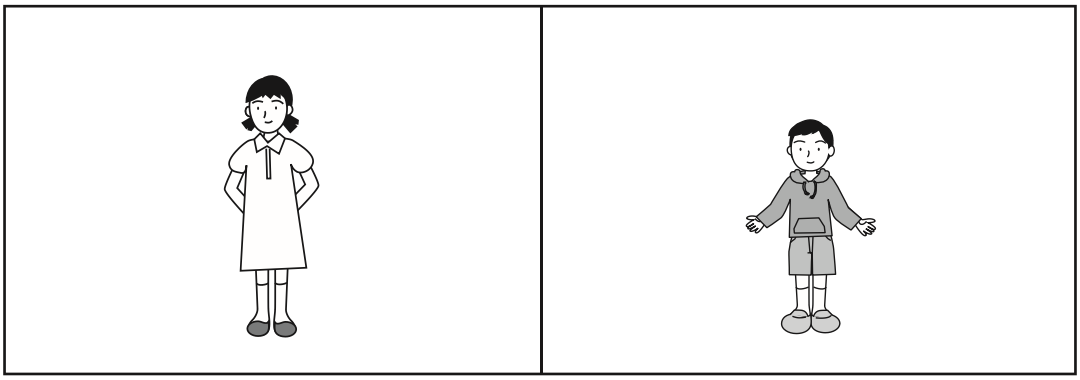